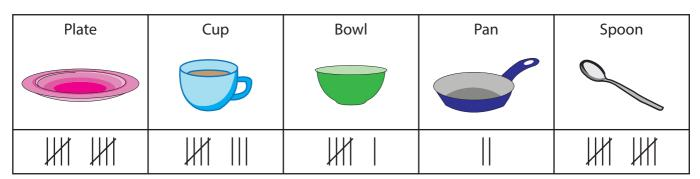


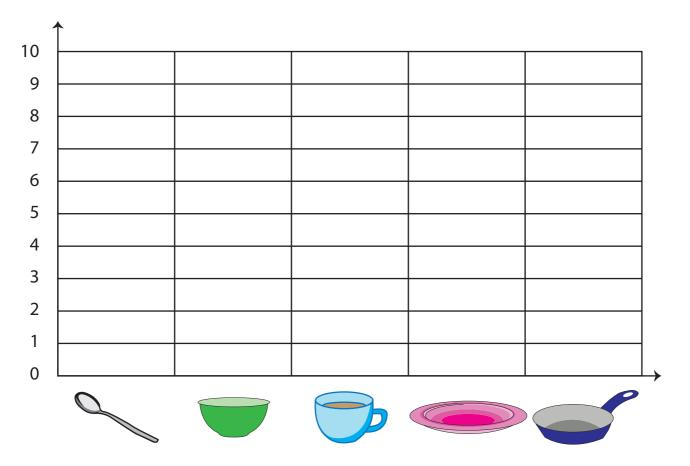
## **Draw and Interpret Bar Graph**

Name _	
Score	

BG:19

Lily purchased some kitchen articles and presented them in the tally chart. Color the bar graph and answer the questions.





- 1) How many cups were Lily purchased?
- 2) Which item purchased the least?
- 3) Which item purchased 6 in number?
- 4) Which two items did she purchase equally?



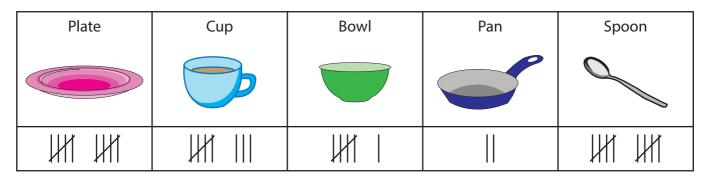
## **Draw and Interpret Bar Graph**

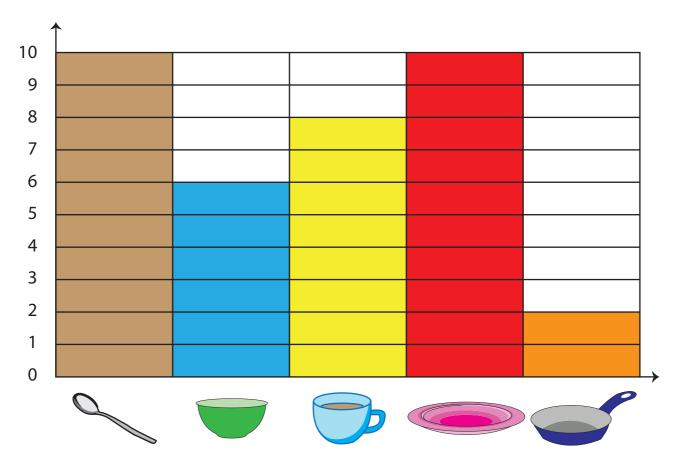
Name			
Score			

**Answer key** 

BG:19

Lily purchased some kitchen articles and presented them in the tally chart. Color the bar graph and answer the questions.





1) How many cups were Lily purchased?

8 cups

2) Which item purchased the least?

pan

3) Which item purchased 6 in number?

bowl

4) Which two items did she purchase equally?

spoon and plate