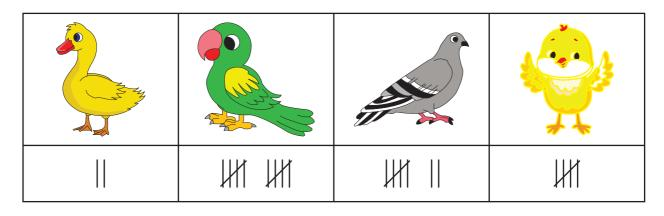
	Bar Graph - Tally Marks
8 0	


Name _____

Score _____

BG:18

Martin took the list of birds in his home and recorded the details in the tally chart. Draw the bar graph for the tally chart.





www.mathsharpeners.com



Bar Graph - Tally Marks

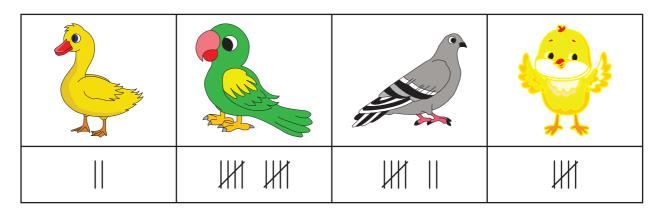
Name _____

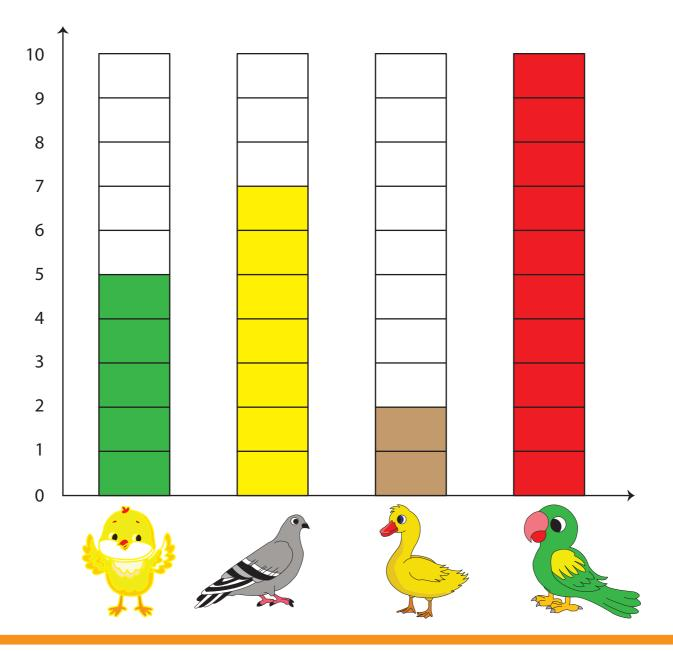
Score _____

Answer key

BG:18

Martin took the list of birds in his home and recorded the details in the tally chart. Draw the bar graph for the tally chart.





www.mathsharpeners.com