Bar Graph - Tally Marks

Name _____

Score _____

BG:17

Linda picks a variety of flowers in her garden. She represents the number of each type of flower in the tally chart. Draw the bar graph for the tally chart.

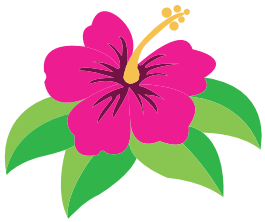	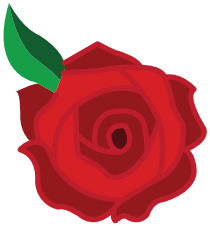	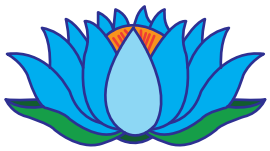	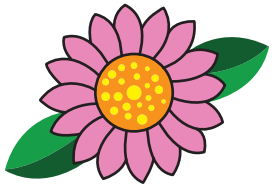
𝍸 𝍸	𝍸 𝍷𝍷𝍷𝍷	𝍸 𝍷𝍷𝍷	𝍷𝍷𝍷

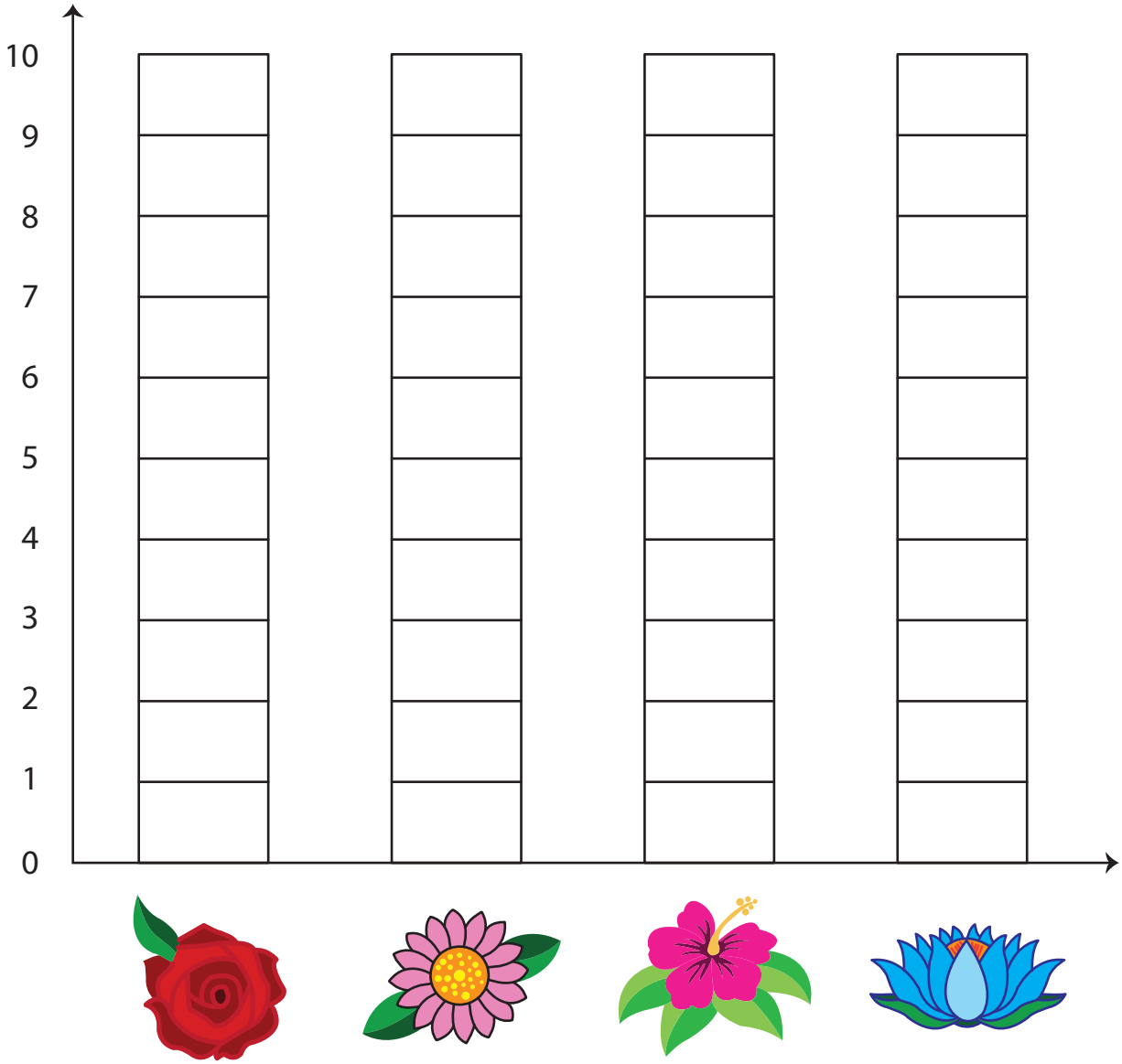

Bar Graph - Tally Marks

Name _____

Score _____

Answer key

BG:17

Linda picks a variety of flowers in her garden. She represents the number of each type of flower in the tally chart. Draw the bar graph for the tally chart.

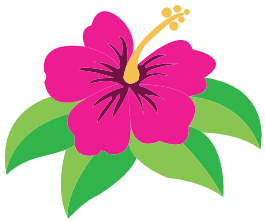	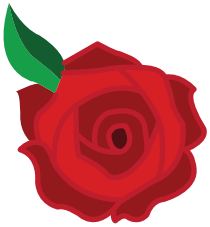	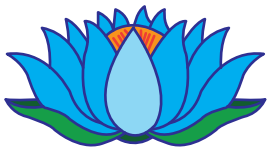	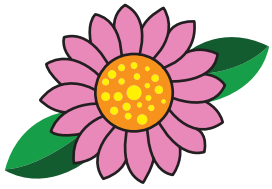
𝍸 𝍸	𝍸 𝍷𝍷𝍷𝍷	𝍸 𝍷𝍷𝍷	𝍷𝍷𝍷

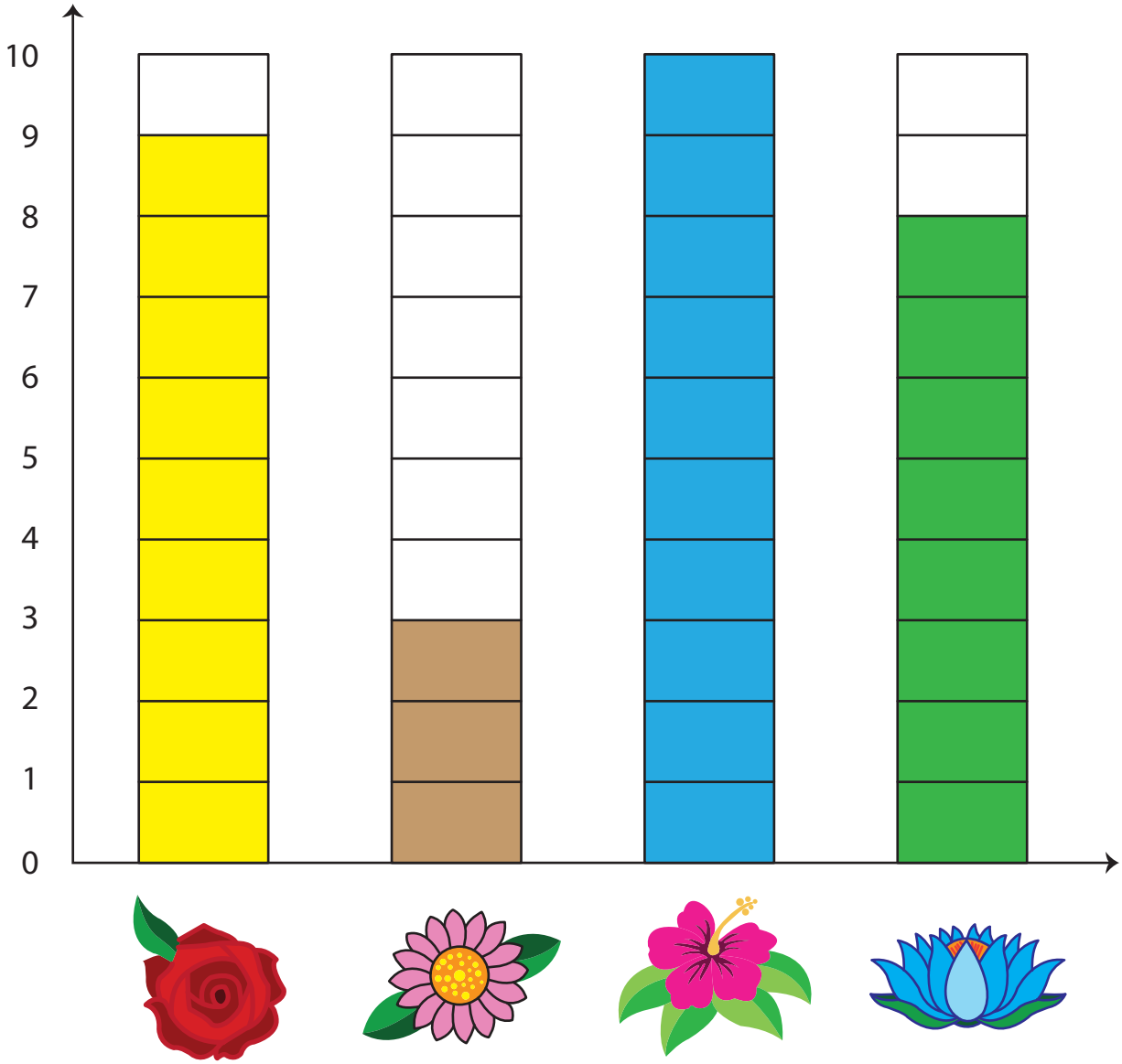