Drawing Bar Graph

Name _____

Score _____

BG:09

Look at the pictures given below to write the number of animals of each kind and draw a bar graph.

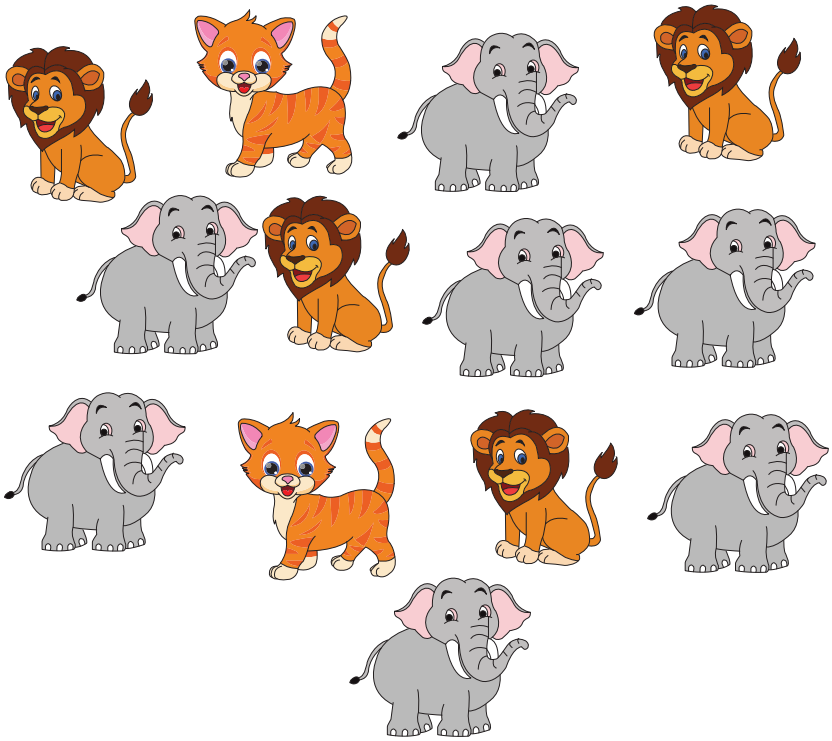

Animals	How many
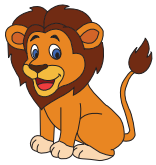	
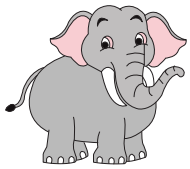	
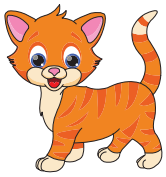	

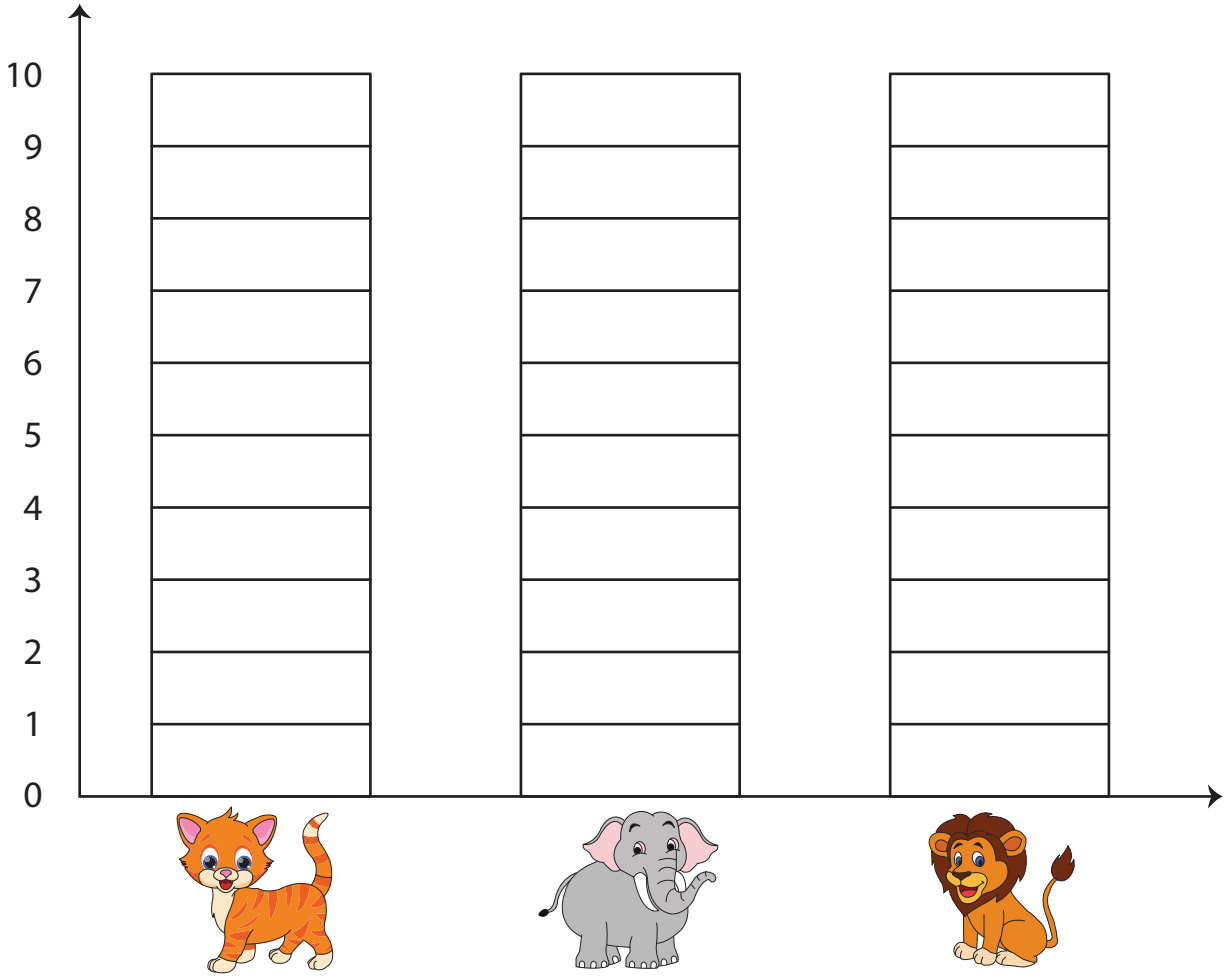

Drawing Bar Graph

Name _____

Score _____

Answer key

BG:09

Look at the pictures given below to write the number of animals of each kind and draw a bar graph.

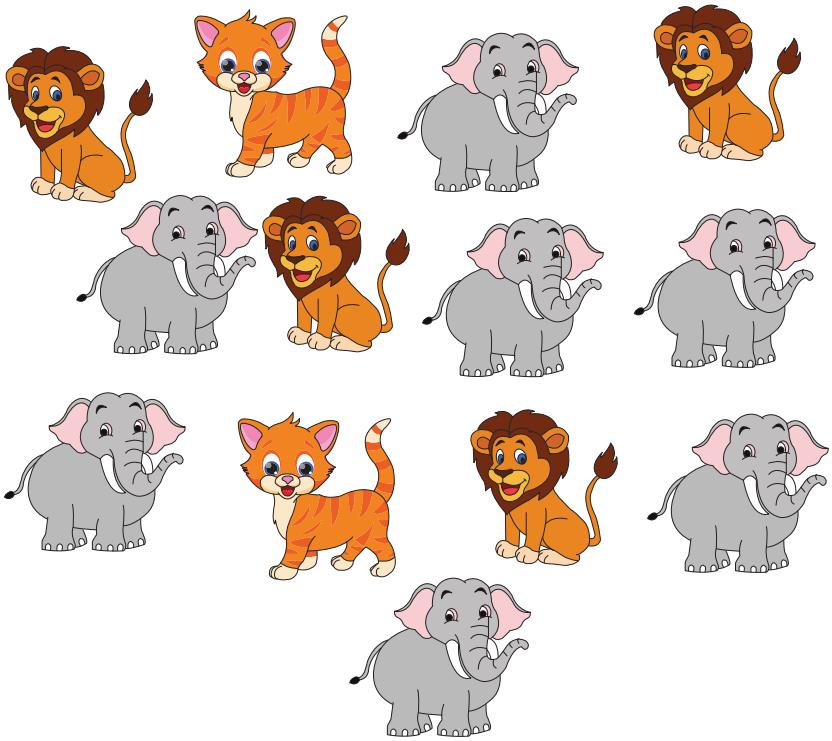

Animals	How many
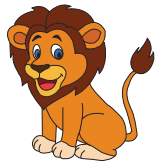	4
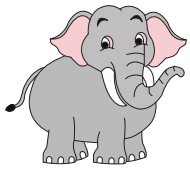	7
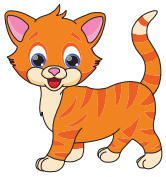	2

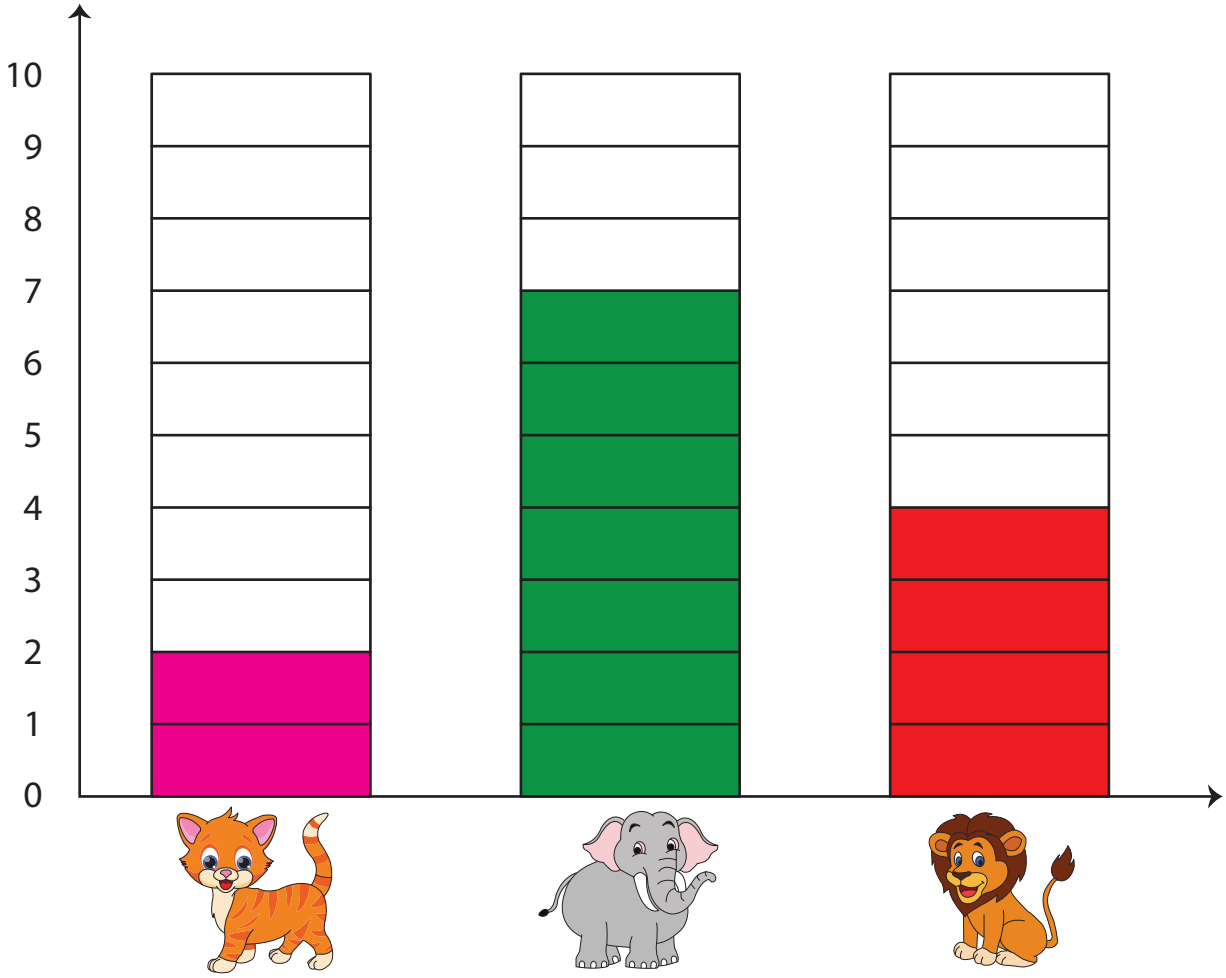